Dividing Unit Fractions with a Numberline

Name:

Use the numberline to solve each problem. The first is marked for you.

1)

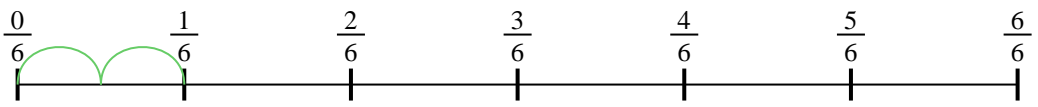

$\frac{1}{6} \div 2$

2)

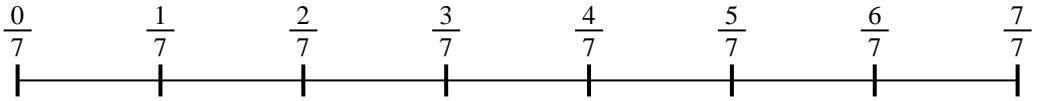

$\frac{1}{7} \div 3$

3)

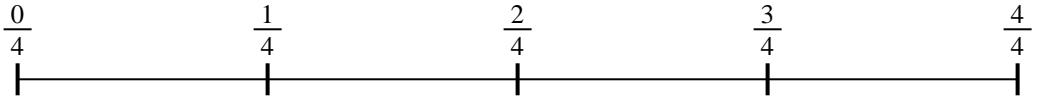

$\frac{1}{4} \div 2$

4)

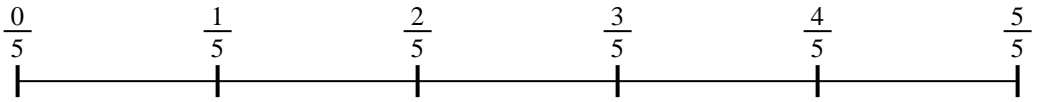

$\frac{1}{5} \div 4$

5)

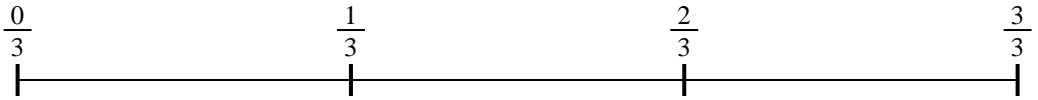

$\frac{1}{3} \div 6$

6)

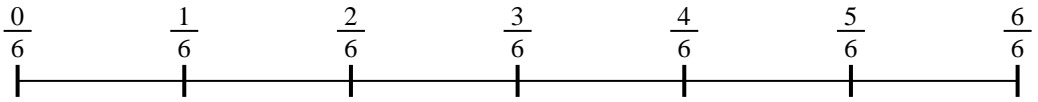

$\frac{1}{6} \div 6$

7)

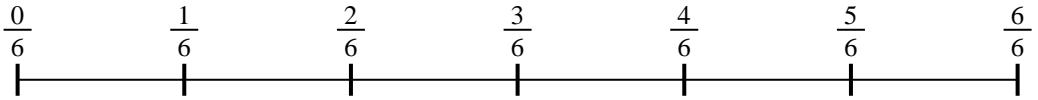

$\frac{1}{6} \div 5$

8)

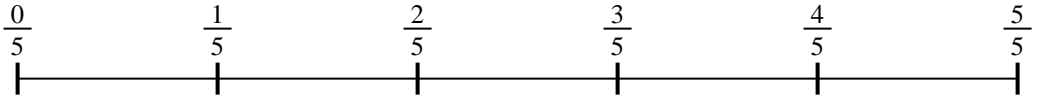

$\frac{1}{5} \div 5$

9)

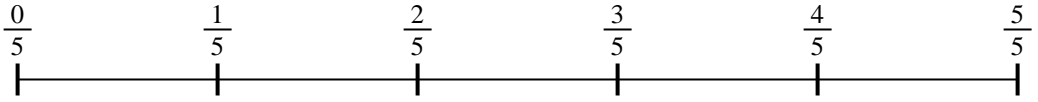

$\frac{1}{5} \div 2$

Answers

1. _____
2. _____
3. _____
4. _____
5. _____
6. _____
7. _____
8. _____
9. _____

1-9	89	78	67	56	44	33	22	11	0

Dividing Unit Fractions with a Numberline Name: **Answer Key**

Use the numberline to solve each problem. The first is marked for you.

1)

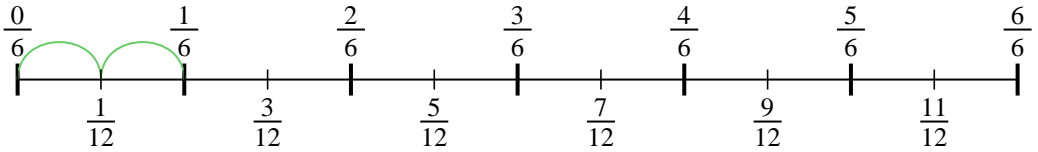

$\frac{1}{6} \div 2$

2)

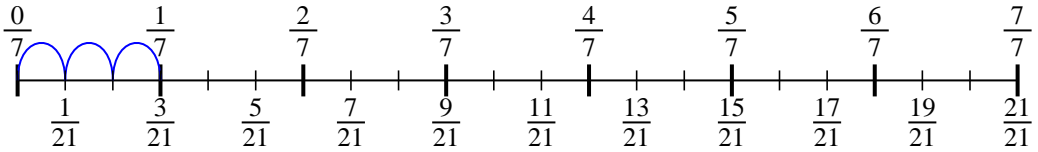

$\frac{1}{7} \div 3$

3)

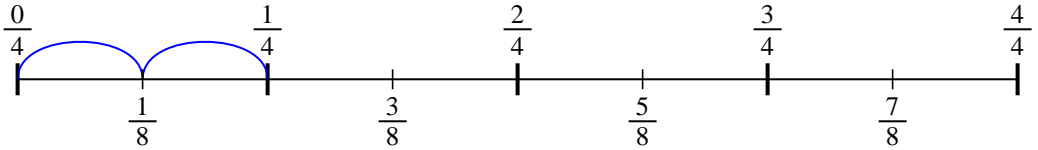

$\frac{1}{4} \div 2$

4)

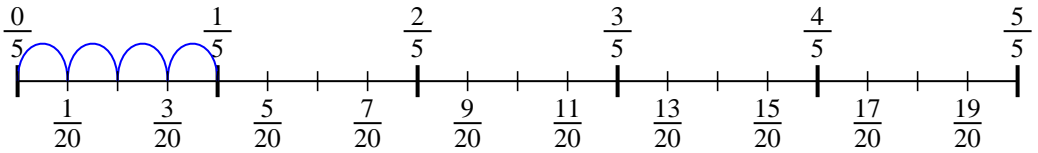

$\frac{1}{5} \div 4$

5)

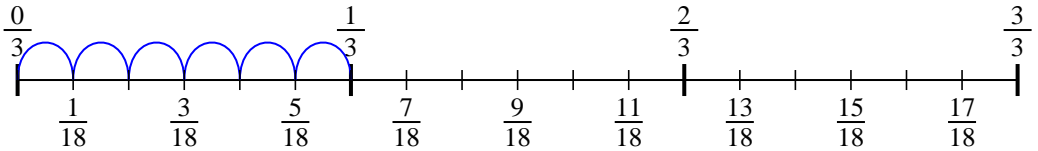

$\frac{1}{3} \div 6$

6)

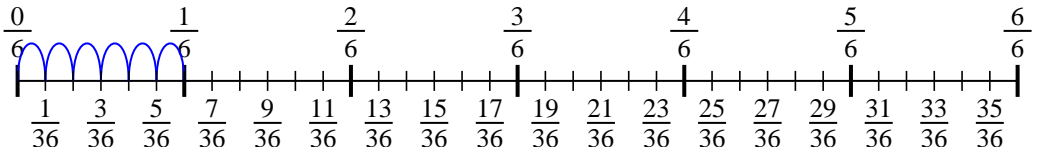

$\frac{1}{6} \div 6$

7)

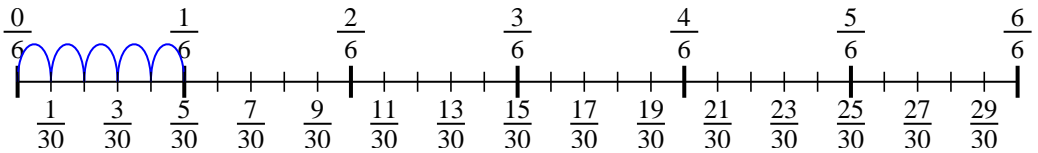

$\frac{1}{6} \div 5$

8)

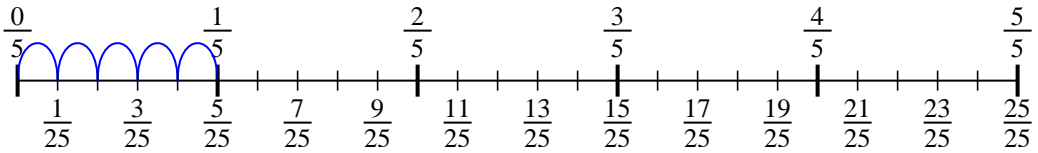

$\frac{1}{5} \div 5$

9)

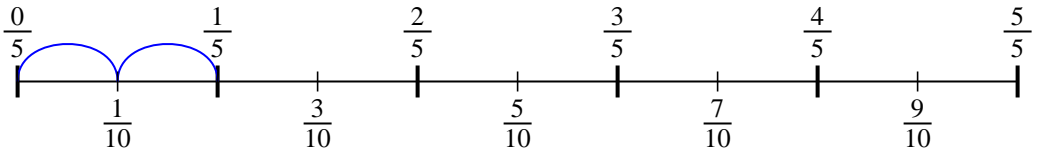

$\frac{1}{5} \div 2$

Answers

1. $\frac{1}{12}$
2. $\frac{1}{21}$
3. $\frac{1}{8}$
4. $\frac{1}{20}$
5. $\frac{1}{18}$
6. $\frac{1}{36}$
7. $\frac{1}{30}$
8. $\frac{1}{25}$
9. $\frac{1}{10}$

1-9	89	78	67	56	44	33	22	11	0

Dividing Unit Fractions with a Numberline Name:

Use the numberline to solve each problem. The first is marked for you.

$^1/_{30}$	$^1/_{12}$	$^1/_{36}$	$^1/_{21}$
$^1/_{18}$	$^1/_{25}$	$^1/_{8}$	$^1/_{20}$
$^1/_{10}$			

1)

2)

3)

4)

5)

6)

7)

8)

9)

Answers

1. _____
2. _____
3. _____
4. _____
5. _____
6. _____
7. _____
8. _____
9. _____

1-9	89	78	67	56	44	33	22	11	0